

1

2

3

4

5

6

7

8

9

10

11

12

13

14

15






16







17







18





19

20







 <p>A 4x5 grid of black circles. The top two rows are complete. The third row has 5 circles. The fourth row has 2 circles in the first two columns.</p>	 <p>A 4x5 grid of black circles. The top three rows are complete. The fourth row has 3 circles in the first three columns.</p>
 <p>A 4x5 grid of black circles. The top three rows are complete. The fourth row has 4 circles in the first four columns.</p>	 <p>A 4x5 grid of black circles. All circles are present in all four rows.</p>